SA EXAM PAPERS

YOUR LEADING PAST YEAR EXAM PAPER PORTAL

Visit SA Exam Papers

www.saexampapers.co.za

basic education

Department:
Basic Education
REPUBLIC OF SOUTH AFRICA

NATIONAL SENIOR CERTIFICATE

GRADE 12

CIVIL TECHNOLOGY

FEBRUARY/MARCH 2016

MEMORANDUM

MARKS: 200

This memorandum consists of 16 pages.

Copyright reserved

QUESTION 1: CONSTRUCTION, SAFETY AND MATERIAL

1.1 1.1.1
- The person is using a table and chairs to reach the required height. ✓
- The person is not using the appropriate safety equipment. (1)

ANY ONE OF THE ABOVE OR ANY OTHER ACCEPTABLE ANSWER

1.1.2 The person can use a ladder or scaffolding to reach the required height. ✓ (1)

1.2 1.2.1
- When using a grinder the sparks can burn your face. ✓
- When using a grinder the sparks can damage your eyes.
- When painting the paint can splash in your eyes.
- When cutting or chiselling wood the wood splinters can get into your face. (1)

ANY ONE OF THE ABOVE OR ANY OTHER ACCEPTABLE ANSWER

1.2.2
- When working with cement you will inhale the dust and it can cause lung problems. ✓
- When sawing/sanding wood you will inhale the dust. (1)

ANY ONE OF THE ABOVE OR ANY OTHER ACCEPTABLE ANSWER

1.2.3
- You can get an injury when heavy objects fall on your feet. ✓
- You can get an injury when stepping onto nails, screws or any other sharp object.
- You won't have the insulation protection when coming in contact with electricity. (1)

ANY ONE OF THE ABOVE OR ANY OTHER ACCEPTABLE ANSWER

1.3
- Ensure that workers maintain a safe distance from material that is moving overhead ✓
- Seek help to move material that is too heavy to handle alone. ✓
- Ensure that there are enough workmen to carry heavy loads. ✓
- The material must be secured firmly.
- When material is being moved by a hoist a qualified person must operate the hoist. (3)

ANY THREE OF THE ABOVE OR ANY OTHER ACCEPTABLE ANSWER

1.4 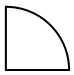 Quarter round/ Quadrant✓ 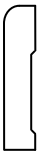 Skirting ✓ (2)

1.5 1.5.1 Channel-iron ✓ (1)

1.5.2
- The steel profile is grey ✓
- Prone to rust
- A good conductor of heat
- Malleable
- Doesn't bend easily
- Welds well
- Can easily be joined

(1)

ANY ONE OF THE ABOVE OR ANY OTHER ACCEPTABLE ANSWER

1.6
- Stone is used to add bulk to the concrete. ✓
- Stone makes the mix more economical. ✓
- Using stone in concrete reduces the paste content and therefore makes the concrete more stable. ✓
- The quantity of stone also determines the strength of the concrete.
- Stone also reduces shrinkage and deformations.

(3)

ANY THREE OF THE ABOVE OR ANY OTHER ACCEPTABLE ANSWER

1.7
- Beneath concrete floors. ✓
- Under window sills. ✓
- At roofs/under roof covering. ✓
- Under the wall of the super structure.

(3)

ANY THREE OF THE ABOVE OR ANY OTHER ACCEPTABLE ANSWER

1.8 Damp proof course is used to prevent damp/moisture to enter a building. ✓ (1)

1.9 1.9.1 Stretcher bond (1)

1.9.

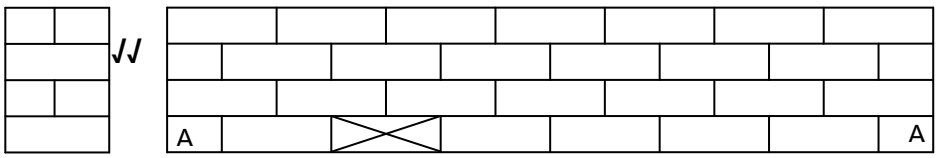

2 END VIEW

(2)

1.9.3

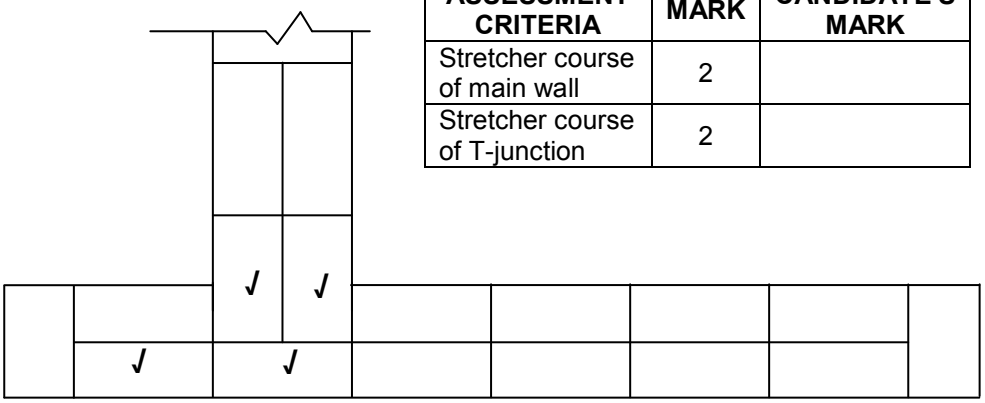

ASSESSMENT CRITERIA	MARK	CANDIDATE'S MARK
Stretcher course of main wall	2	
Stretcher course of T-junction	2	

(4)

1.10
- Clay/Slate tiles ✓
- Galvanised corrugated iron sheets ✓
- Galvanised IBR roof sheeting
- Thatch roof
- Cement fibre sheet (2)

ANY TWO OF THE ABOVE OR ANY OTHER ACCEPTABLE ANSWER

1.11
- Timber frames need regular maintenance. ✓
- Timber is expensive since imported hardwood is scarce. ✓
- Timber cannot be effectively burglar-proofed.
- Timber is prone to attacks by insects and fungi.
- Timber is not fire resistant. (2)

ANY TWO OF THE ABOVE OR ANY OTHER ACCEPTABLE ANSWER

[30]

QUESTION 2: ADVANCED CONSTRUCTION AND EQUIPMENT

2.1 2.1.1 Portable electric planer ✓ (1)

2.1.2 This machine is mainly used to plane:
- edges. ✓
- ends. ✓
- bevels.
- rebates.
- chamfers.

(2)

ANY TWO OF THE ABOVE OR ANY OTHER ACCEPTABLE ANSWER

2.1.3
- It can remove more than 2 mm of wood at once.✓
- It planes more accurately.
- It planes much faster than a hand plane. (1)

ANY ONE OF THE ABOVE OR ANY OTHER ACCEPTABLE ANSWER

2.1.4 By using a generator on site this machine can still be used. ✓ (1)

2.2 2.2.1
- Measuring of heights ✓
- Measuring of distances ✓
- Measuring of angles (2)

2.2.2
- The telescopic level/dumpy level ✓
- The tripod ✓
- Telescopic staff ✓ (3)

2.3

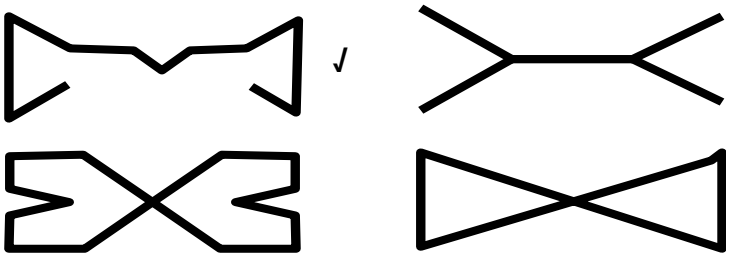

✓

(1)

ANY ONE OF THE ABOVE

2.4 When you build cavity walls. ✓ (1)

2.5 2.5.1 Pre-stressed concrete ribs/Concrete ribs/Ribs. ✓ (1)

2.5.2
- Ribbed bar ✓
- Twisted rib bar
- Square twisted bar
- Round bar (1)

ANY ONE OF THE ABOVE OR ANY OTHER ACCEPTABLE ANSWER

2.5.3
- It acts as additional reinforcement. ✓
- The steel mesh can be tied to the triangular reinforcing of the rib with binding wire.
- Ensure effective binding between concrete and rib. (1)

ANY ONE OF THE ABOVE OR ANY OTHER ACCEPTABLE ANSWER

2.5.4 At rib and block floors. ✓ (1)

2.5.5
- Spraying with water
- A patent sealer can be used
- Concrete can be covered with wet sand
- Concrete can be covered with hessian
- Concrete can be covered with canvas
- Concrete can be covered with other protective covering (1)

ANY ONE OF THE ABOVE OR ANY OTHER ACCEPTABLE ANSWER

2.5.6
- Flathead prop ✓
- Drop head prop
- Multi prop
- Prop (1)

ANY ONE OF THE ABOVE OR ANY OTHER ACCEPTABLE ANSWER

2.6
- Shutter boards should be cleaned after use. ✓
- All rests/residue of concrete should be removed. ✓
- All holes should be plugged.
- Release agents or emulsion oil should be applied to the shutter boards. (2)

ANY TWO OF THE ABOVE OR ANY OTHER ACCEPTABLE ANSWER

2.7
- Shuttering (formwork) should be strong enough to carry the load of the wet concrete. ✓
- It should be able to bear the mass of people and equipment working on it. ✓
- Formwork material should be made of a material, which can easily be repaired in situ. ✓
- It should be constructed in such a manner that it can be easily removed and erected.
- It must be assembled accurately.
- It must be sealed off to prevent unnecessary loss of concrete, which may lead to honeycombing.
- It must be clean from dirt such as sawdust and excessive release agent. (3)

ANY THREE OF THE ABOVE OR ANY OTHER ACCEPTABLE ANSWER

2.8 2.8.1 A – Shear bar ✓
B – Stirrup/binders ✓
C – Anchor bar ✓
D – Main bar ✓ (4)

2.8.2 Spacers cover depth blocks/cover depth stand, are used to keep the bars away from shuttering boards (formwork). ✓ (1)

2.9
- Soleplates are used to create a level surface onto which the scaffold can be erected. ✓
- It is used to prevent the scaffolding from sinking into the ground.
- It spreads the load of the scaffold, materials and workmen evenly onto the ground. (1)

ANY ONE OF THE ABOVE OR ANY OTHER ACCEPTABLE ANSWER

2.10 2.10.1 The weep-hole must be inserted above the horizontal damp-proof course of the external part of the wall. ✓ (1)

2.10.2 Allow water penetrating the outside wall to drain out of the building. ✓ (1)

2.10.3
- The cavity ensures that no water will penetrate the inner wall. ✓
- The cavity provides insulation against heat. ✓
- The cavity provides insulation against cold.
- The cavity provides insulation against sound. (2)

ANY TWO OF THE ABOVE OR ANY OTHER ACCEPTABLE ANSWER

2.10.4 Weak concrete mixture ✓ (1)

2.10.5 110 + 50 + 110 ✓ = 270 ✓ (2)

2.11 Waterproof gypsum board/fibre cement board/marine plywood ✓ (1)

2.12 Normal/Strip foundations are used. ✓ (1)

2.13 Centre ✓ (1)

2.14 Intrados ✓ (1)
[40]

QUESTION 3: CIVIL SERVICES

3.1	3.1.1	B ✓	(1)
	3.1.2	E ✓	(1)
	3.1.3	D ✓	(1)
	3.1.4	C ✓	(1)
	3.1.5	A ✓	(1)

3.2
- PVC pipe ✓
- Copper pipe ✓
- Galvanized pipe ✓ (3)

3.3	3.3.1	It is to provide water to the tap. ✓	(1)
	3.3.2	Cap **B** is removable to provide access to the inside of the pipe. ✓	(1)
	3.3.3	Waste water pipe/PVC pipe/Galvanised pipe ✓	(1)
	3.3.4	40 mm/50 mm ✓	(1)
	3.3.5	It is used to anchor the pipe to the wall. ✓	(1)
	3.3.6	It is used to guide the wastewater directly into the gully. ✓	(1)
	3.3.7	100 mm interior/110 mm exterior ✓	(1)

3.3.8
- The purpose is to form a water seal/water trap/water lock. ✓
- To prevent bad odours and gasses from the sewer entering back into the building. (1)

ANY ONE OF THE ABOVE OR ANY OTHER ACCEPTABLE ANSWER

	3.3.9	P – trap ✓	(1)
3.4	3.4.1	Wash tub ✓	(1)
	3.4.2	Sewer line/drain pipes ✓	(1)
	3.4.3	Safety valve ✓	(1)
	3.4.4	Storm water drain pipes ✓	(1)

3.5
- It contains chemicals that are poisonous to the bacteria in the tank. ✓
- The tank will fill up quickly and block the system. ✓ (2)

3.6	A – Stopcock ✓	(1)
	B – Pressure control valve ✓	(1)
	C – Vacuum breaker ✓	(1)
	D – Drain cock/Cold water inlet ✓	(1)
	E – Drip tray ✓	(1)
	F – Safety valve/Hot water outlet ✓	(1)
	G – Hot water cylinder/Geyser ✓	(1)
		[30]

QUESTION 4: QUANTITIES, MATERIALS AND JOINING

4.1	4.1.1	1 130 mm ✓	(1)
	4.1.2	150 mm ✓	(1)
	4.1.3	114 mm ✓	(1)
	4.1.4	Window stile ✓	(1)
	4.1.5	44 mm ✓	(1)
	4.1.6	54 mm ✓	(1)
	4.1.7	4 ✓	(1)
4.2	4.2.1	B ✓	(1)
	4.2.2	A ✓	(1)
	4.2.3	D ✓	(1)
	4.2.4	C ✓	(1)
	4.2.5	D ✓	(1)

4.3
- Galvanising hoop iron is used to tie down or attach roof trusses to the brickwork. ✓
- To fix wall plates to walls.
- For cross bracing of roof trusses.
- To secure timber frames to brick work.
- To join existing brickwork to new brickwork (1)

ANY ONE OF THE ABOVE OR ANY OTHER ACCEPTABLE ANSWER

4.4 Steel nails ✓ (1)

4.5
- Rawl bolts ✓
- Chemical fasteners in conjunction with threaded rods and nuts
- Sleeve anchors can be used. (1)

ANY ONE OF THE ABOVE OR ANY OTHER ACCEPTABLE ANSWER

4.6

4.6.1

A	B	C	D
			Internal measurement of:
			Long walls = 10 040 ✓ - 2/220 ✓
			= 9 600 ✓
			Short walls = 5 240 ✓ - 2/220 ✓
			= 4 800 ✓

(6)

4.6.2

A	B	C	D
1/	9, 6 ✓		Internal area of room:
	x 4, 8 ✓	46, 08 m^2 ✓	Inside length = 9 600 mm
			Inside width = 4 800 mm
			Area is 46,08 m^2

(3)

4.6.3

A	B	C	D
1/	0,6 ✓		Area of one tile:
	x 0,6 ✓	0, 36 m^2 ✓	Size of one tile = 600 mm x 600 mm
			Area is 0, 36 m^2
			Total no. of tiles $= \frac{\text{Internal area of room}}{\text{Area of one tile}}$
			$= \frac{46{,}08}{0{,}36}$ ✓✓
			= **128** tiles are needed ✓

(6)
[30]

QUESTION 5: APPLIED MECHANICS

5.1	5.1.1	90 mm x 30 mm = 2 700 mm² ✓	(1)
	5.1.2	60 mm x 60 mm = 3 600 mm² **OR** 3 150 mm² ✓	(1)
	5.1.3	15 mm x 30 mm = 450 mm² ✓	(1)
	5.1.4	2 700 mm + 3 600 mm – 450 mm = 5 850 mm² ✓	(1)
	5.1.5	55 mm ✓	(1)
	5.1.6	45 mm ✓	(1)
	5.1.7	40 mm ✓	(1)
	5.1.8	45 mm ✓	(1)

5.2

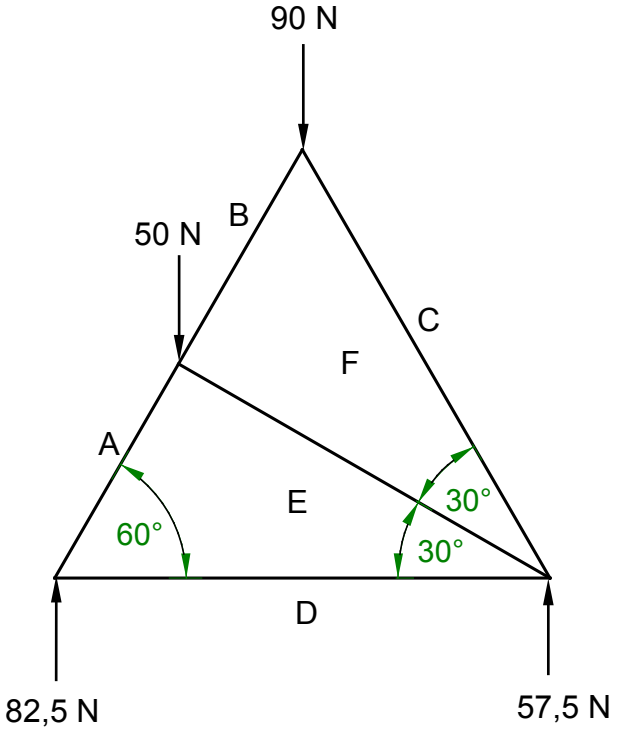

SPACE DIAGRAM

5.2.1

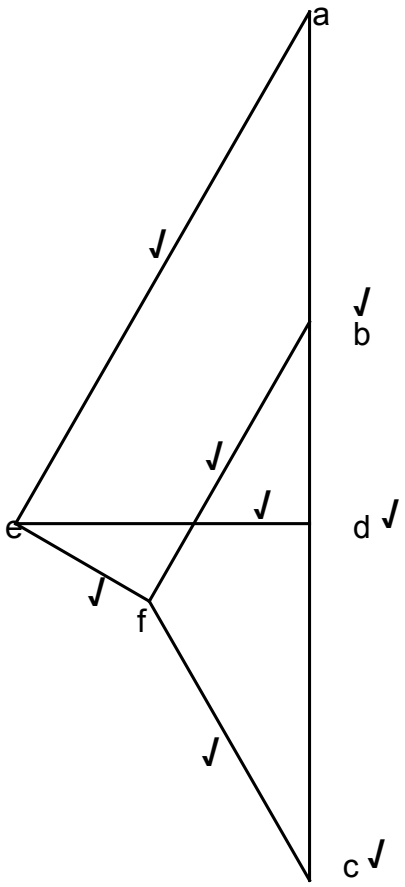

VECTOR DIAGRAM

(8)

5.2.2

MEMBER	NATURE	MAGNITUDE
AE	Strut ✓	95,2 N ✓
DE	Tie ✓	47,6 N ✓

NOT ACCORDING TO SCALE
USE A MASK TO MARK THIS QUESTION
Tolerance of 1 N to either side

(4)

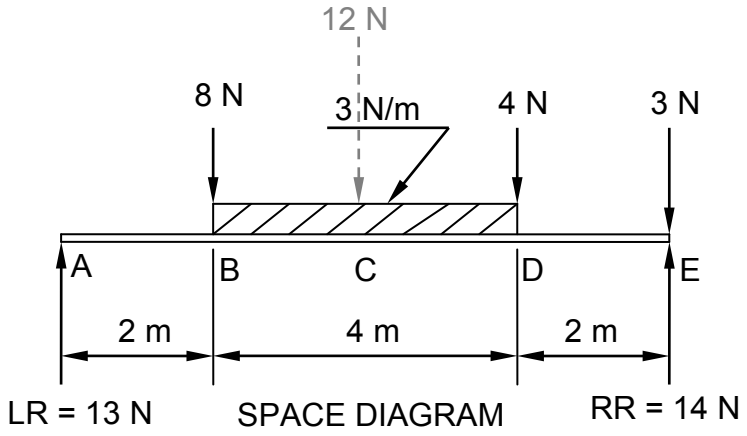
12 N
8 N
3 N/m
4 N
3 N
A
B
C
D
E
2 m
4 m
2 m
LR = 13 N
SPACE DIAGRAM
RR = 14 N

5.3.1

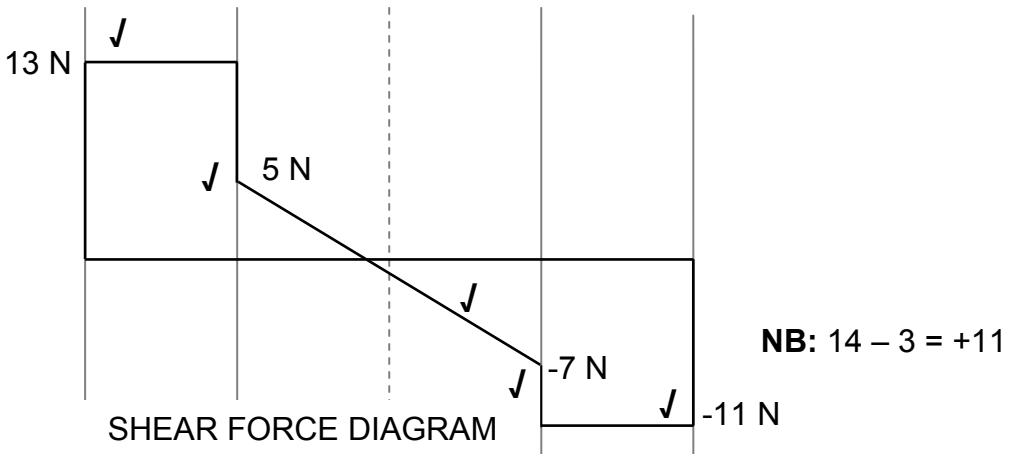
13 N
5 N
-7 N
-11 N
NB: 14 – 3 = +11
SHEAR FORCE DIAGRAM

(5)

5.3.2

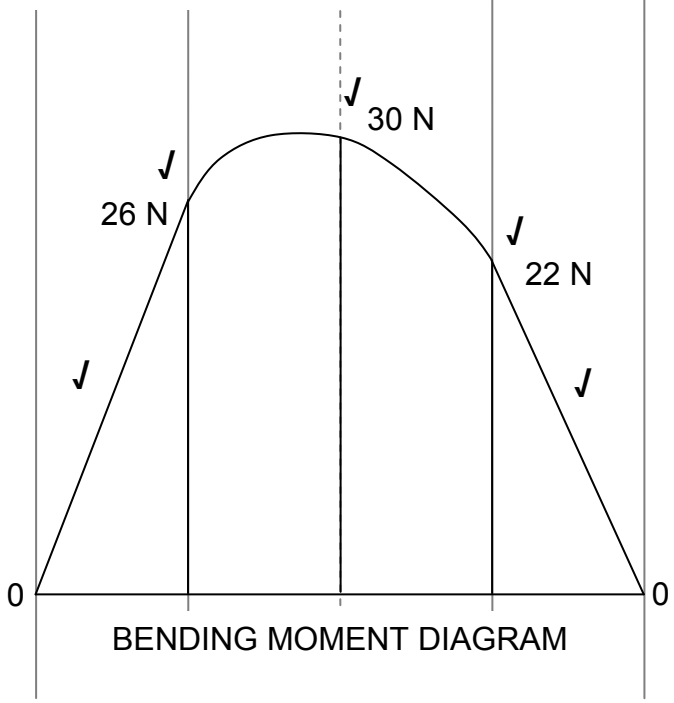
30 N
26 N
22 N
0
0
BENDING MOMENT DIAGRAM

(5)
[30]

ANSWER SHEET 6.1

NO.	QUESTIONS	ANSWERS	MARKS
1	Identify the type of eave construction used in the drawing.	Open/exposed eave	1
2	State the minimum pitch (slope) of number **1**.	10°	1
3	State the standard dimension of number **2**.	114 mm x 38 mm	1
4	Draw the drawing symbol for number **3**.	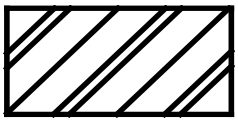	1
5	Name the colour coding for number **3**.	Red	1
6	Explain the purpose of number **4**.	It is used to spread the load of the roof evenly onto the supporting walls of the building.	1
7	State the standard dimension of number **5**.	50 mm x 76 mm	1
8	State the centre-to-centre spacing for number **5**.	900 mm to 1 200 mm	1
9	As a draughtsman, recommend a suitable roof truss for a building with a span of 4 metres.	King post roof truss, SA (Howe) roof truss, W-roof truss, Couple roof	1
10	State the width of the wall indicated by number **6**.	110 mm	1
11	Draw the top view of the layout of a gable roof for the proposed building indicated in the answer column.	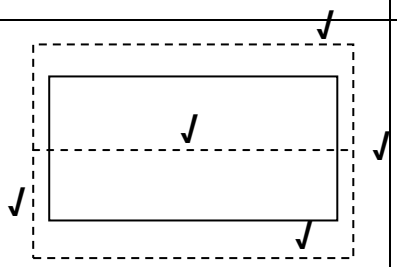	5
		TOTAL	**15**

QUESTION 6:

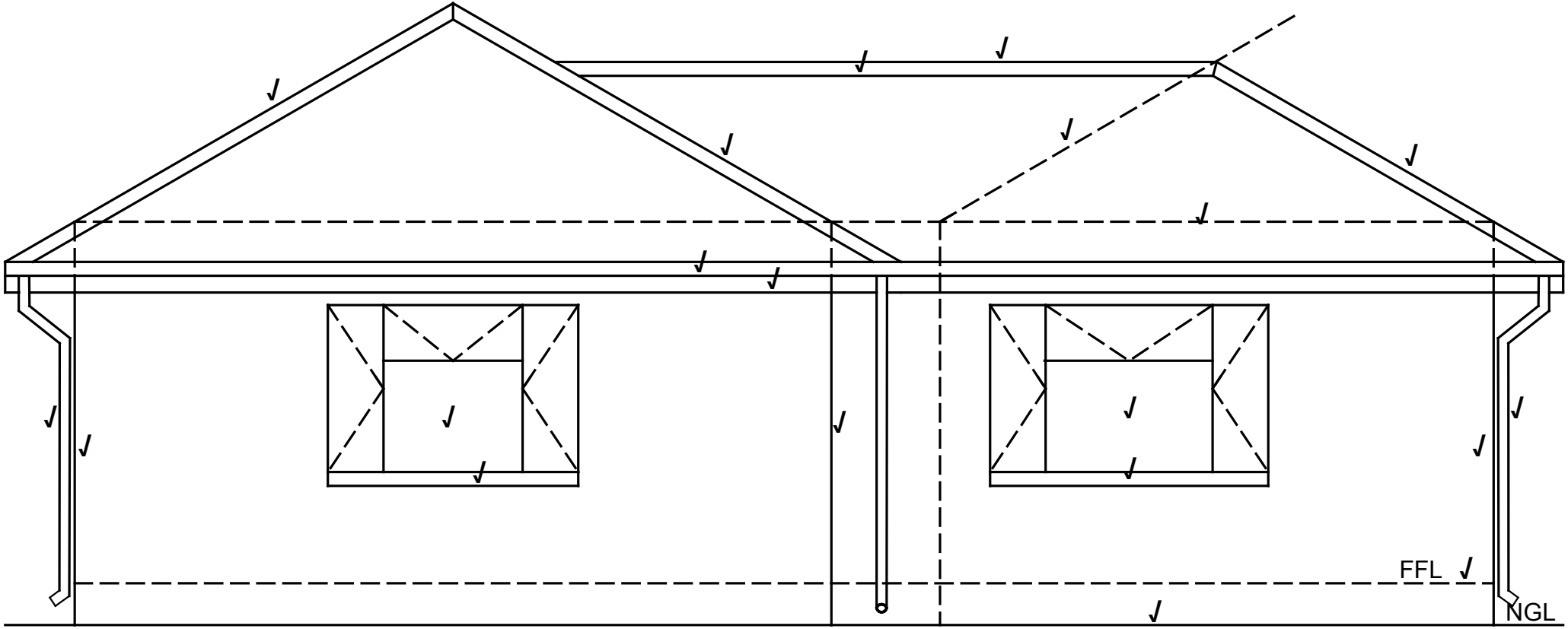

GRAPHICS AND COMMUNICATION

ANSWER SHEET 6.2

ASSESSMENT CRITERIA	MARKS	LM	ASSESSMENT CRITERIA	MARKS	LM
Placement of external walls	3		Ridge capping	1	
NGL (correctly indicated)	1		Determine roof height	2	
FFL (correctly indicated)	1		Print title and scale	2	
Windows	2		Application of scale One or two incorrect = 3 Three or four incorrect = 2 More than five incorrect = 1 No measurement correct = 0	3	
Window sills	2				
Fascia board	1				
Down pipes	2				
Roof (correctly drawn)	4				
Gutter	1		**TOTAL**	**25**	

NOT TO SCALE: USE A MASK TO MARK THIS QUESTION

West elevation ✓ Scale 1: 50 ✓ Application of scale ✓✓✓

[40]

TOTAL: 200

Copyright reserved